A Food-Web

The animals in this food-web were caught by :

.....

These animals are **Top Carnivores**.

These animals are Carnivores

These animals are Herbivores

Arrows show the path taken by food energy as one animal is eaten by another.

Plants are Producers.

They are eaten by the animals in the row above.

www.5kingdoms.co.uk